PhyzJob: Ray Tracing 3
Images in a Converging Lens

INSTRUCTIONS:
a. Determine the location and size of the image by means of a ray diagram. Use *any* two principal rays to locate the image. (It's always a good idea to use a third principal ray to verify the image location.)
b. Draw the image.
c. Indicate whether the image is upright or inverted, enlarged or reduced, and real or virtual.

1.

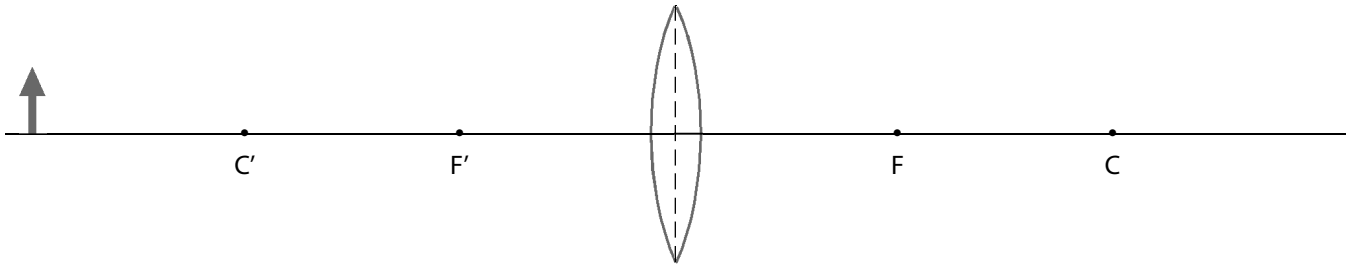

The object distance is greater than the radius of curvature ($o > r$).

The image is __upright __inverted, __enlarged __reduced, and __real __virtual.

2.

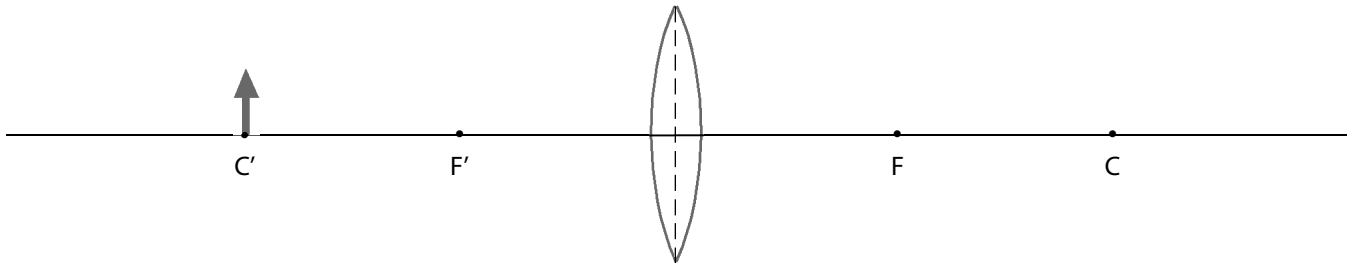

The object distance is equal to the radius of curvature ($o = r$).

The image is __upright __inverted, __enlarged __reduced, and __real __virtual.

3.

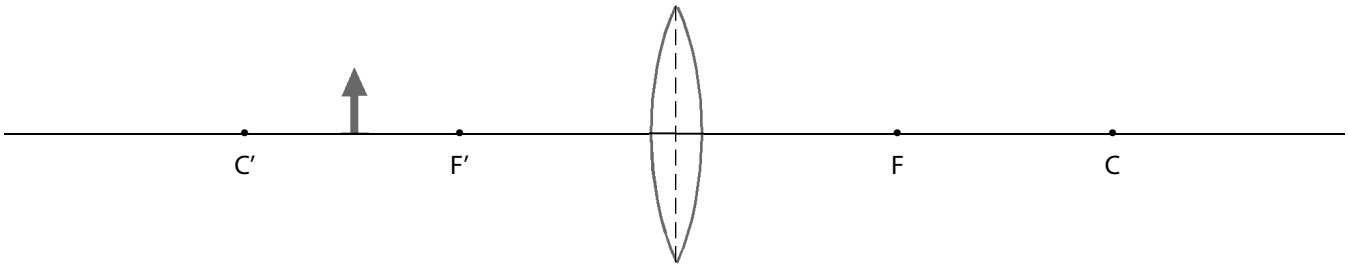

The object distance is less than the radius of curvature but greater than the focal length ($r > o > f$).

The image is __upright __inverted, __enlarged __reduced, and __real __virtual.

The Book of Phyz © Dean Baird. All rights reserved.

4.

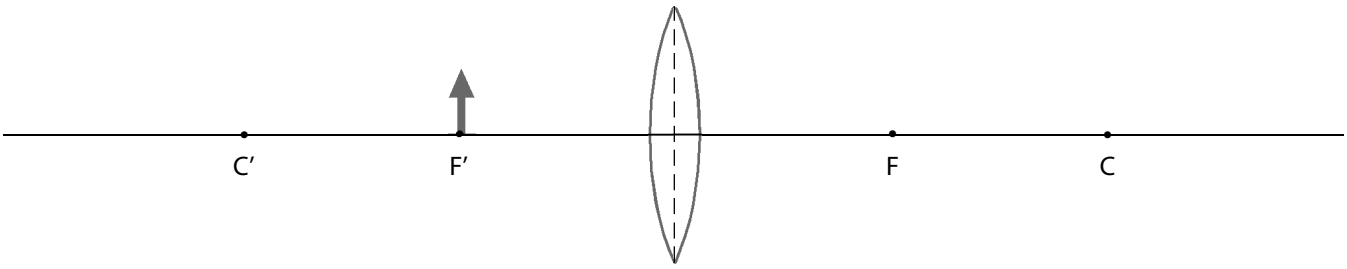

The object distance is equal to the focal length ($o = f$).

The image is __upright __inverted, __enlarged __reduced, and __real __virtual.

5.

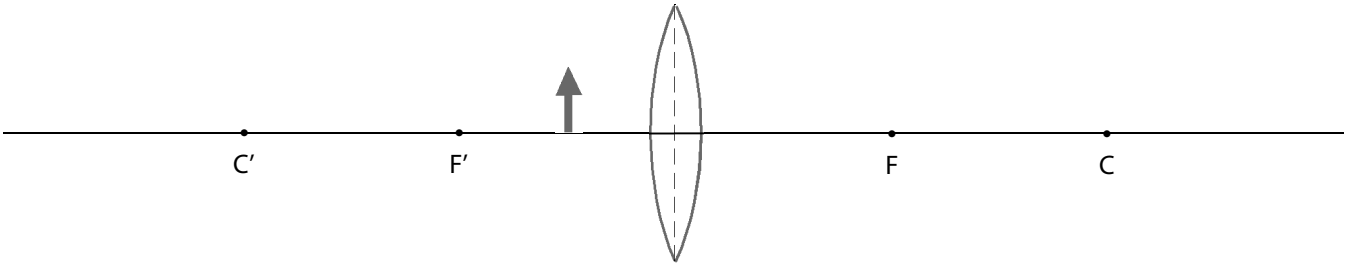

The object distance is less than the focal length ($o < f$).

The image is __upright __inverted, __enlarged __reduced, and __real __virtual.

The Book of Phyz © Dean Baird. All rights reserved.